MAKING 19 WITH SPORTS

Trace a line to the missing number to make **19**.

9 + ? = 19

8

10

12 + ? = 19

7

11

15 + ? = 19

4

3

3 + ? = 19

12

16

Copyright © 2019 Kids Academy Company. All rights reserved

Get more worksheets at www.kidsacademy.mobi