Matching 4-3

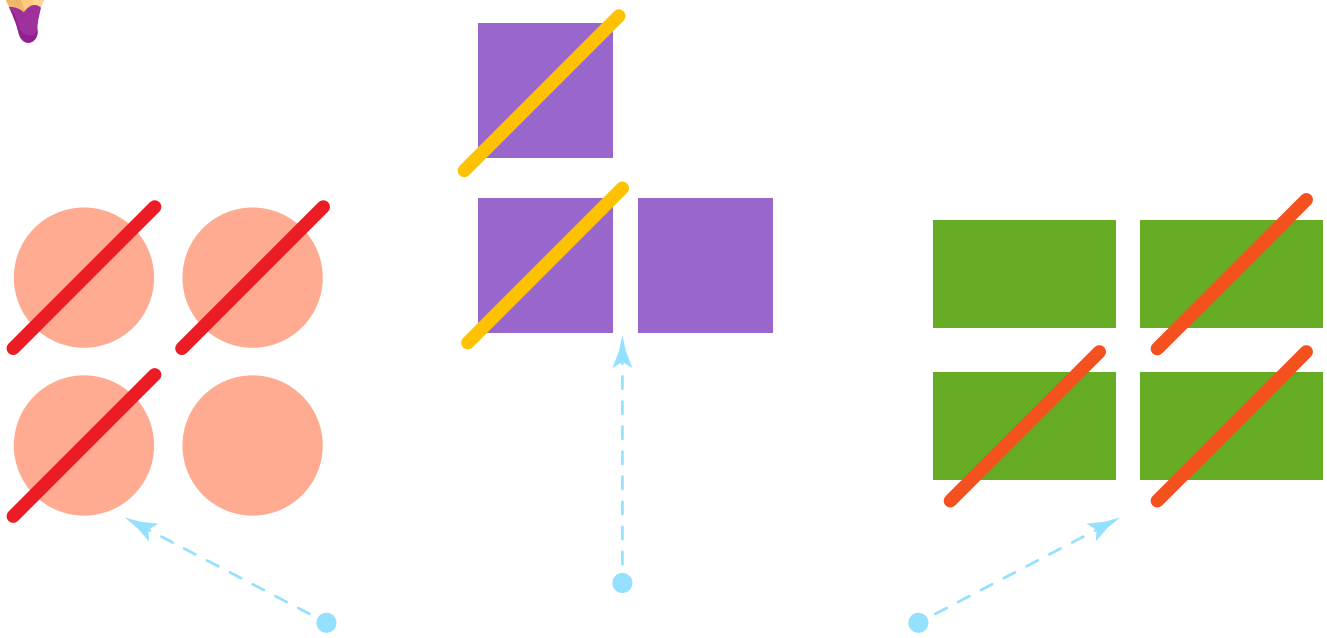

Trace a line to all of the pictures that show 4 - 3.

4-3=?

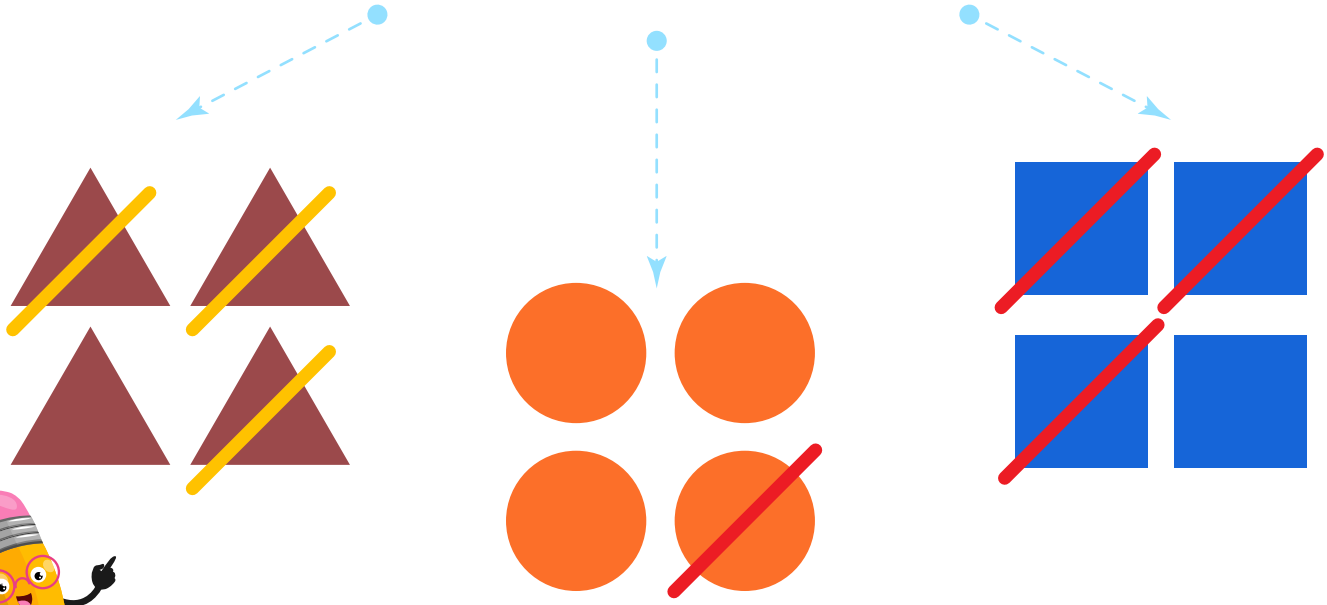

4-3=? 1 2 3

Copyright © 2019 Kids Academy Company. All rights reserved

Get more worksheets at www.kidsacademy.mobi