# PENCIL CASE MATH

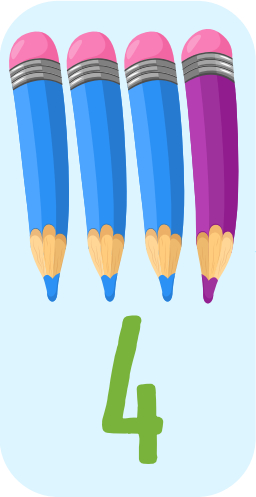

Trace a line to the correct answer.

4

3+1=?

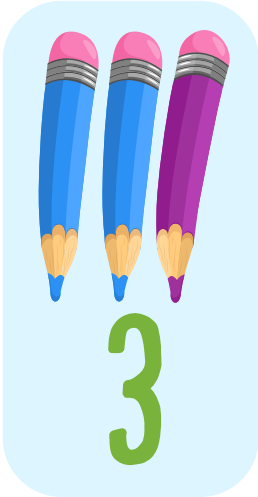

3

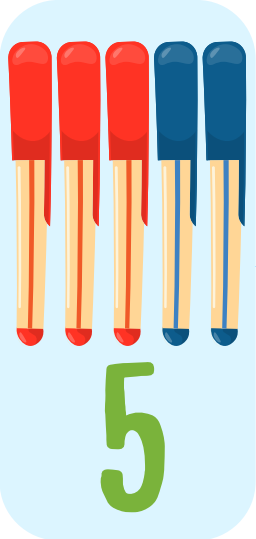

5

3+2=?

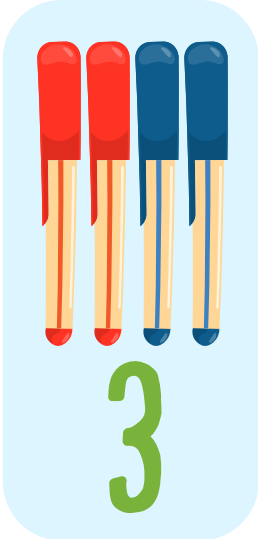

3

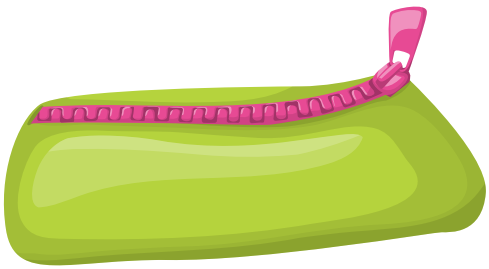

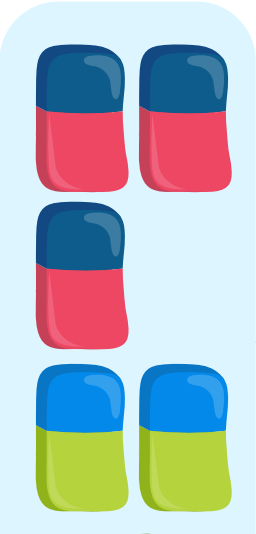

5

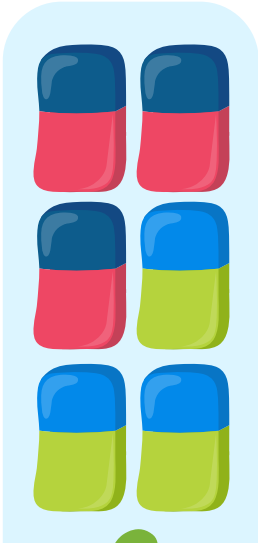

3+3=?

6

Copyright © 2019 Kids Academy Company. All rights reserved

Get more worksheets at www.kidsacademy.mobi