Subtracting from Fives

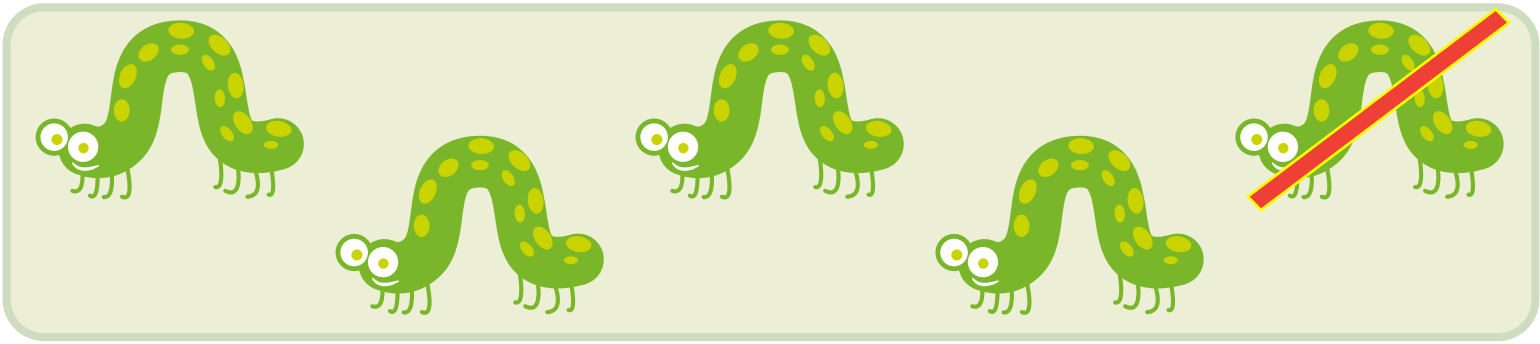

Underline the number sentence that matches the picture.

5-2=3 5-4=1 5-1=4

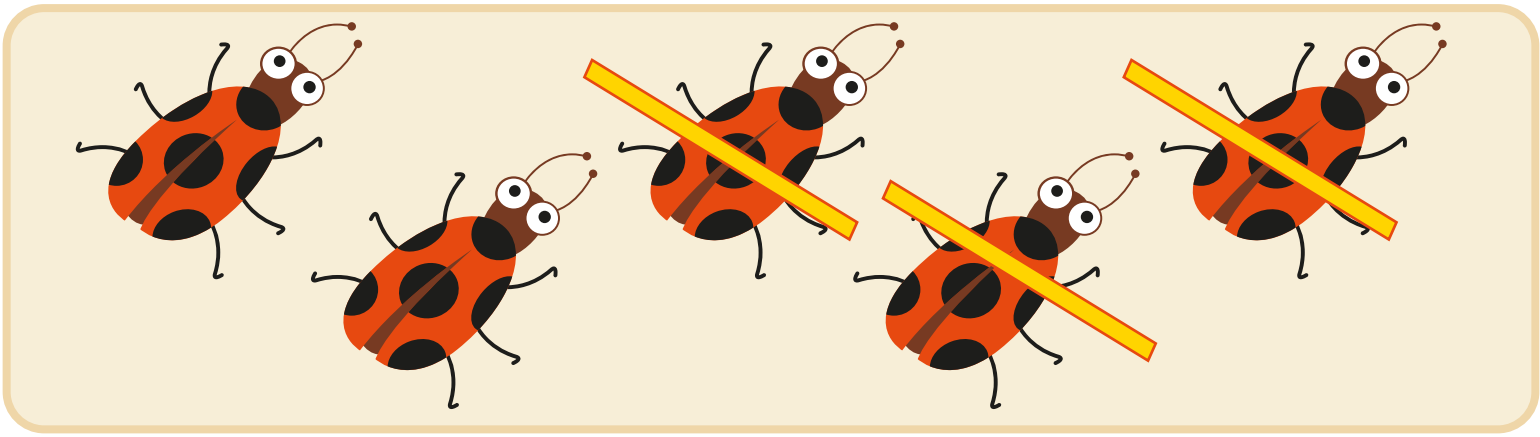

5-3=2 5-4=1 5-2=3

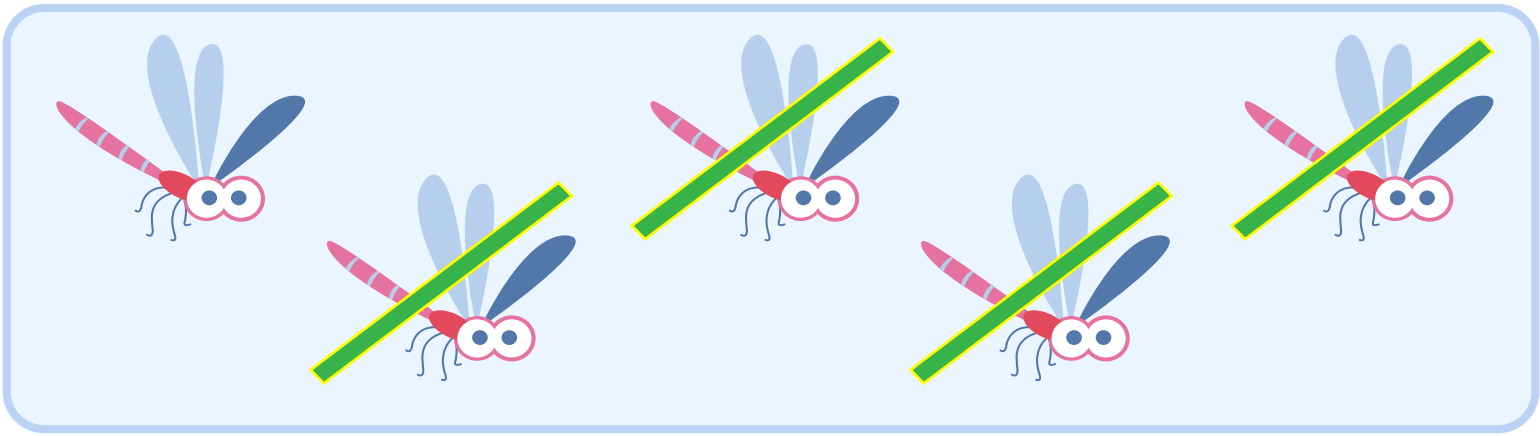

5-3=2 5-4=1 5-5=0

Copyright © 2019 Kids Academy Company. All rights reserved

Get more worksheets at www.kidsacademy.mobi