TAKING AWAY FROM 3

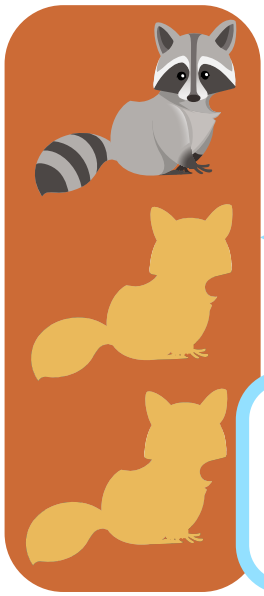

Trace a line to the correct answer.

3-2=?

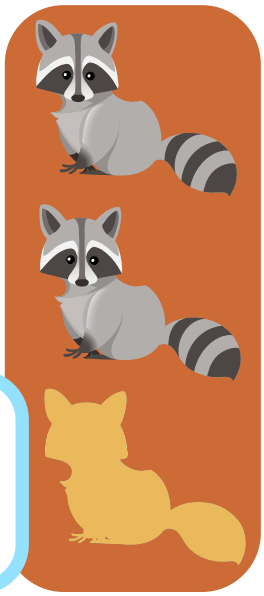

1

2

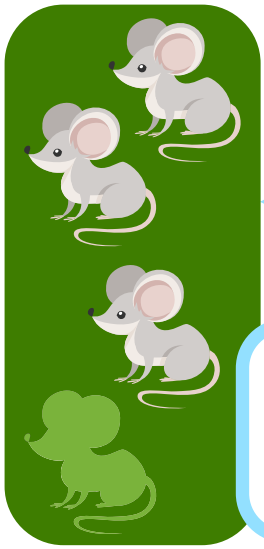

3-1=?

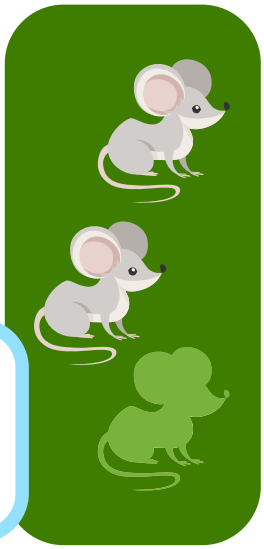

3

2

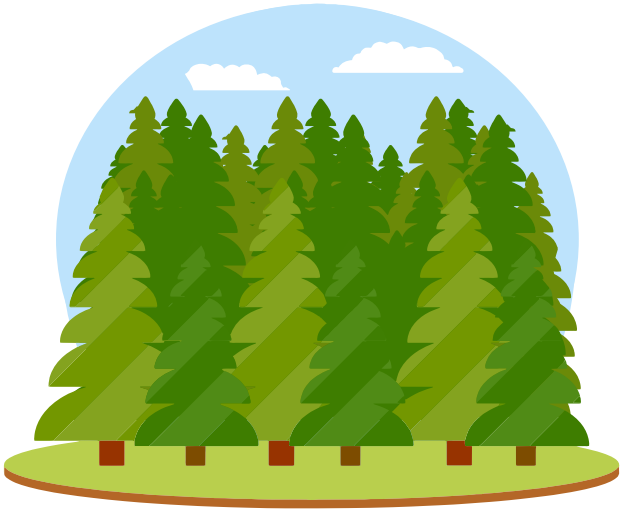

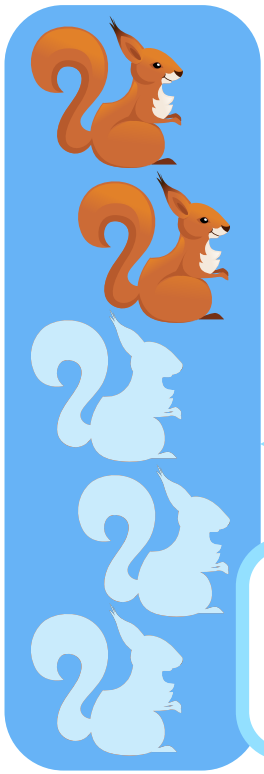

3-0=?

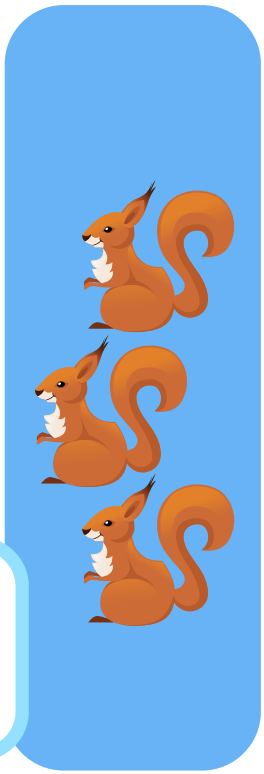

2

3

Copyright © 2019 Kids Academy Company. All rights reserved

Get more worksheets at www.kidsacademy.mobi