Taking Away From 4

Trace a line to the correct answer.

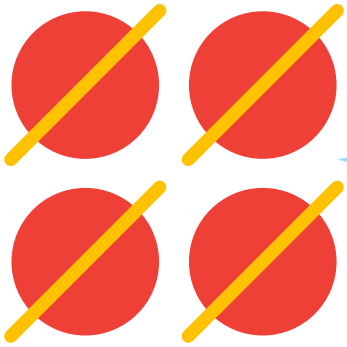

$4-4=?$

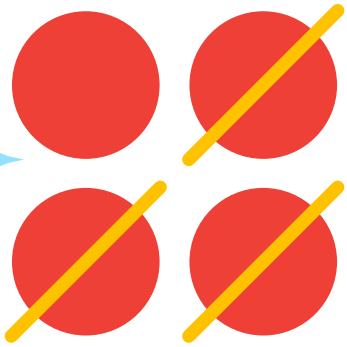

0

1

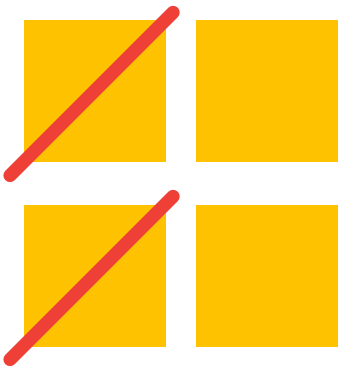

$4-2=?$

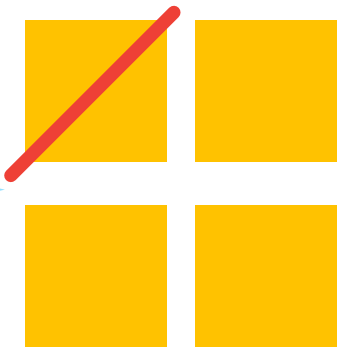

2

3

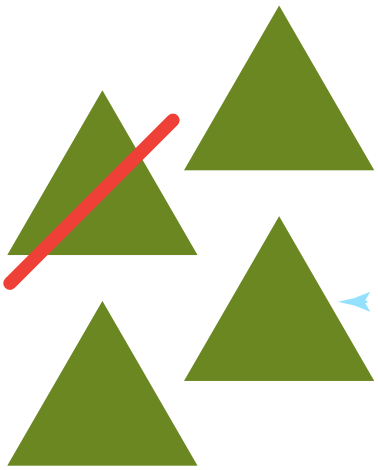

$4-3=?$

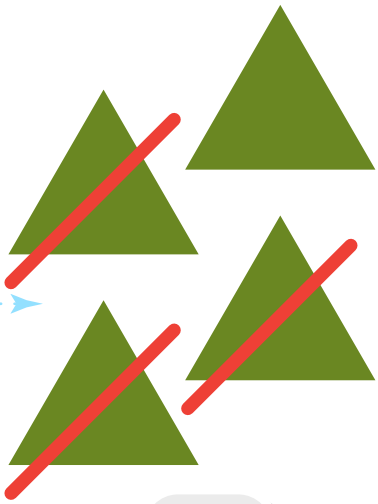

3

1

Copyright © 2019 Kids Academy Company. All rights reserved

Get more worksheets at www.kidsacademy.mobi