TIDE POOL MATH

1.

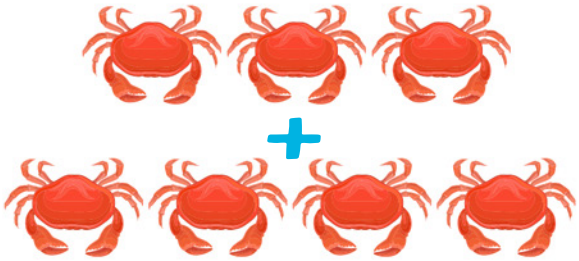

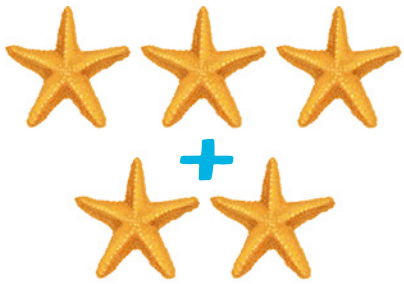

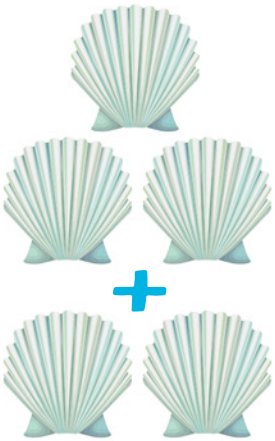

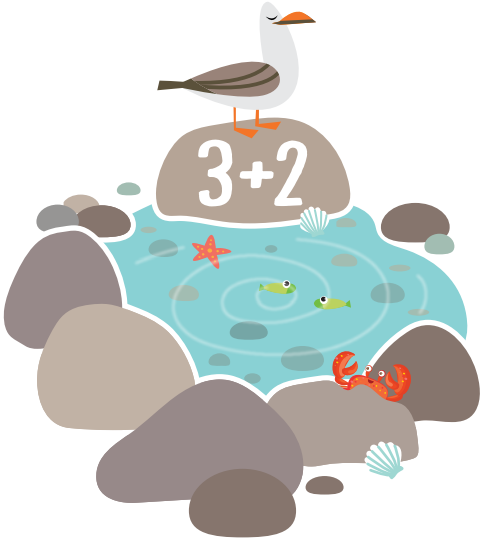

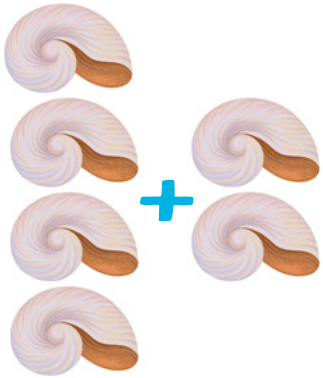

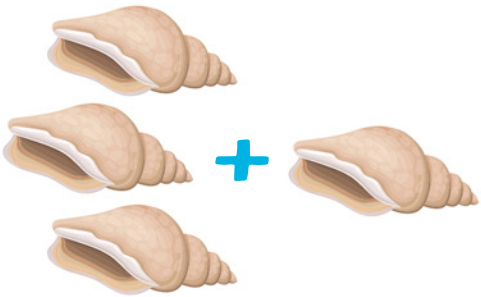

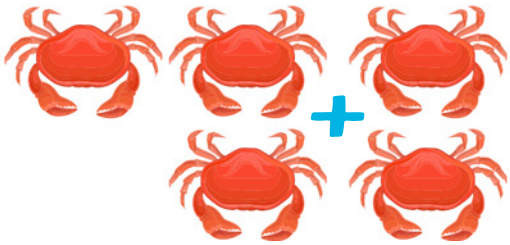

Circle all of the ways to show 3+2.

2. Circle the number that completes the number sentence.

3+2=? 6 5 7

Copyright © 2019 Kids Academy Company. All rights reserved

Get more worksheets at www.kidsacademy.mobi