Counting in Charts.
Numbers 11, 12, 13

Count the dots in the rows and trace the numbers!

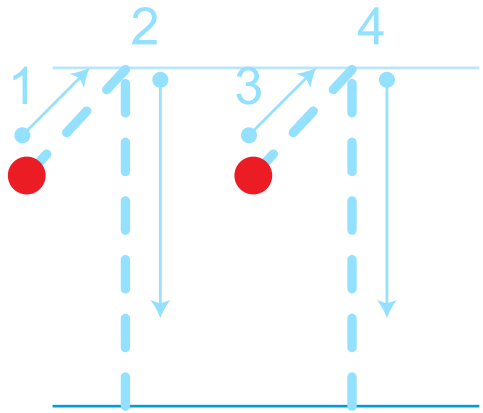

Ten	● ● ● ● ● ● ● ● ● ●
Ones	●

10 + 1

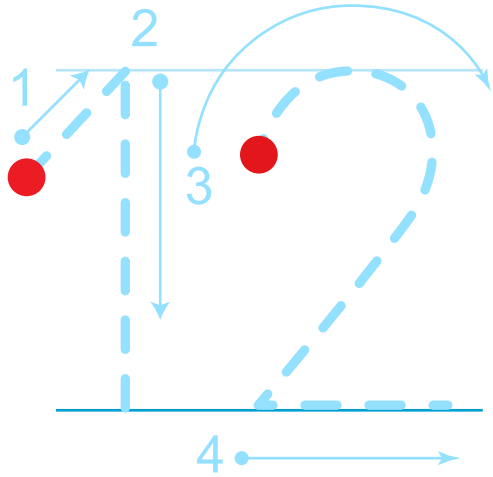

Ten	● ● ● ● ● ● ● ● ● ●
Ones	● ●

10 + 2

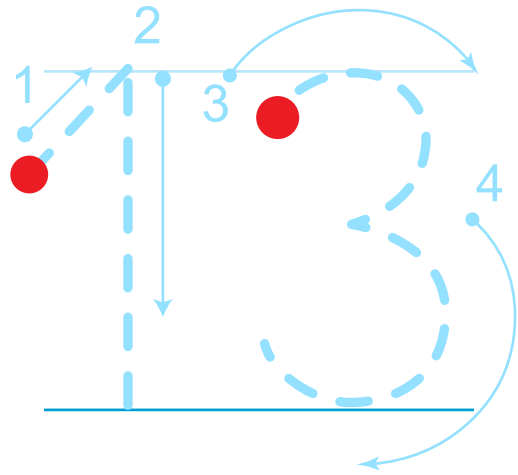

Ten	● ● ● ● ● ● ● ● ● ●
Ones	● ● ●

10 + 3

Copyright © 2017 Kids Academy Company. All rights reserved

Get more worksheets at www.kidsacademy.mobi