Learning about measuring in inches

Example:

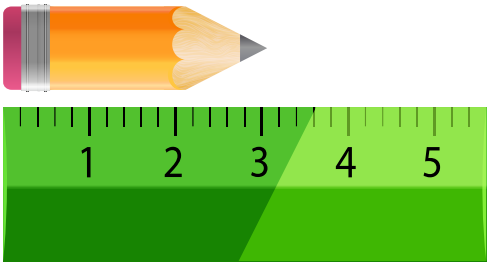

The pencil measures: 3 inches long.

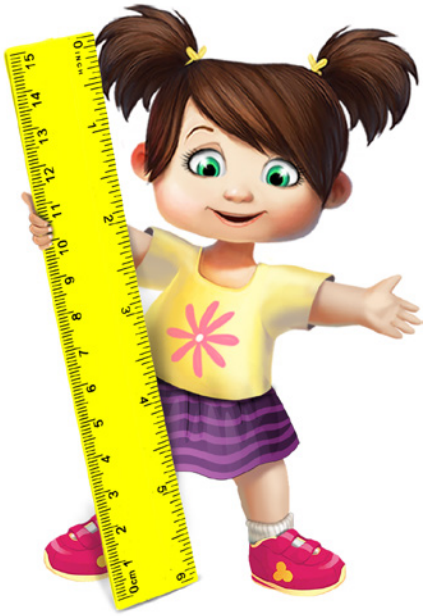

How long are these pencils?
Circle the correct answer.

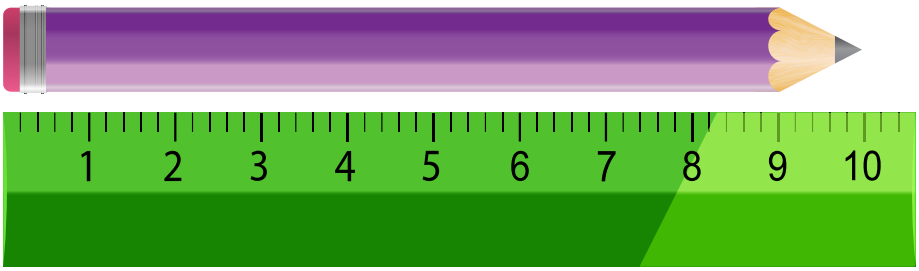

6 10 4

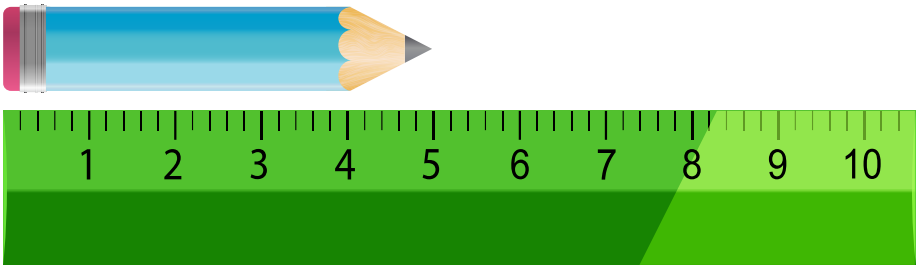

3 2 5

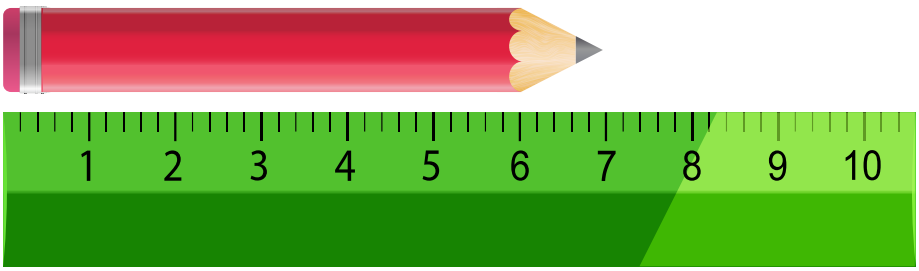

7 1 8

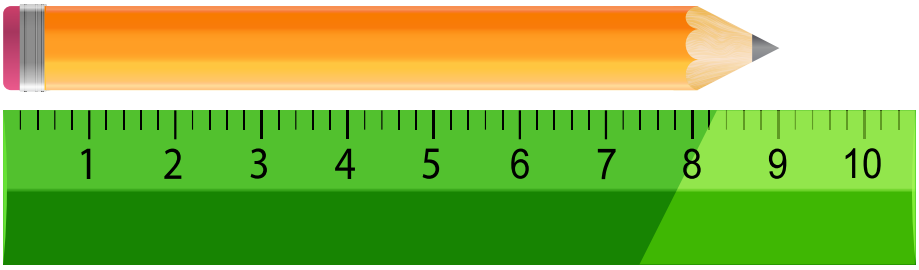

3 5 9

Copyright © 2015 Kids Academy Company. All rights reserved

Get more worksheets at www.kidsacademy.mobi