Measurement: Cups, Pints and Quarts

Use cups, pints and quarts to compare volumes.
Circle which holds more.

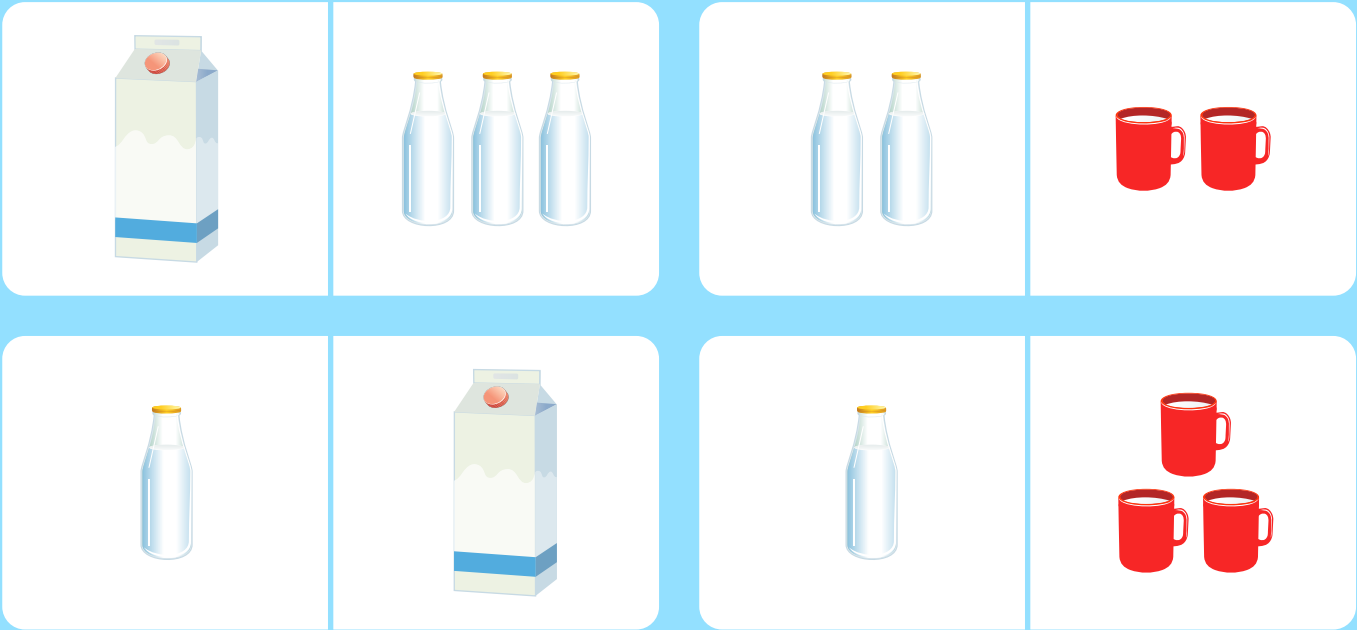

Circle which can hold the same amount.

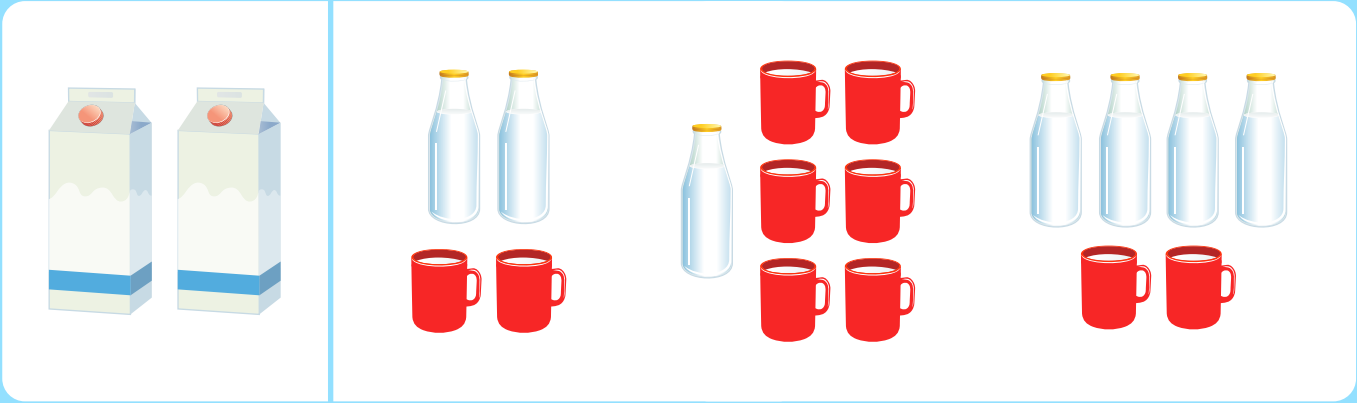

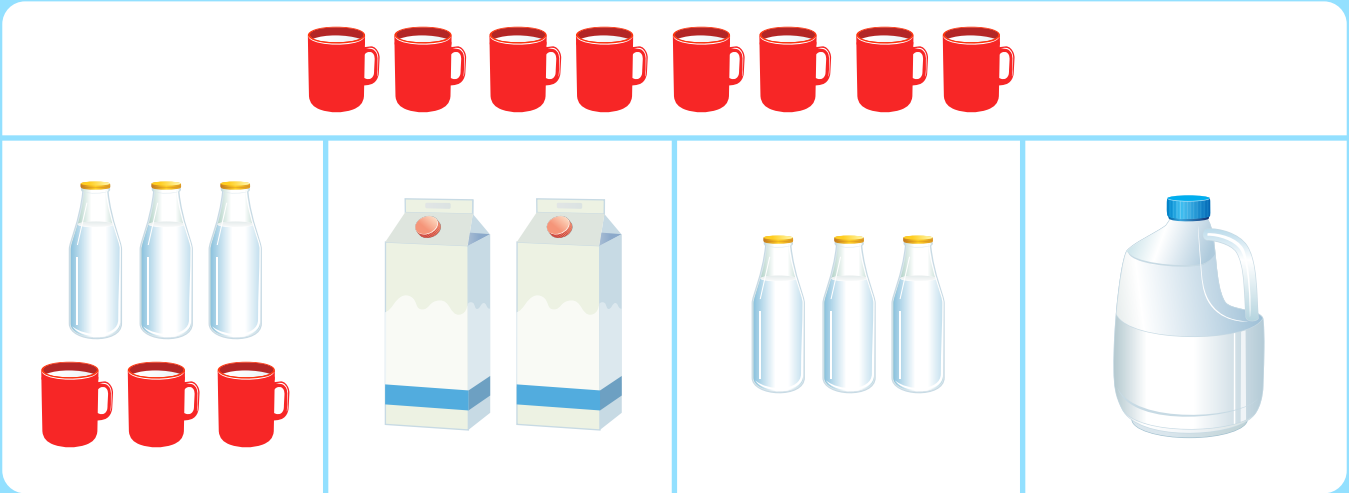

Circle which holds the same amount as these?

Copyright © 2015 Kids Academy Company. All rights reserved

Get more worksheets at www.kidsacademy.mobi