Jungle Math: Height

Look at the pictures. Check the correct answer.

Check the elephant that is taller.

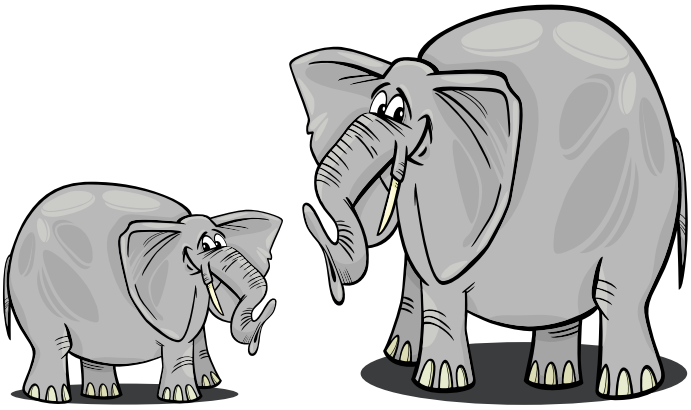

Check the palm tree that is shorter.

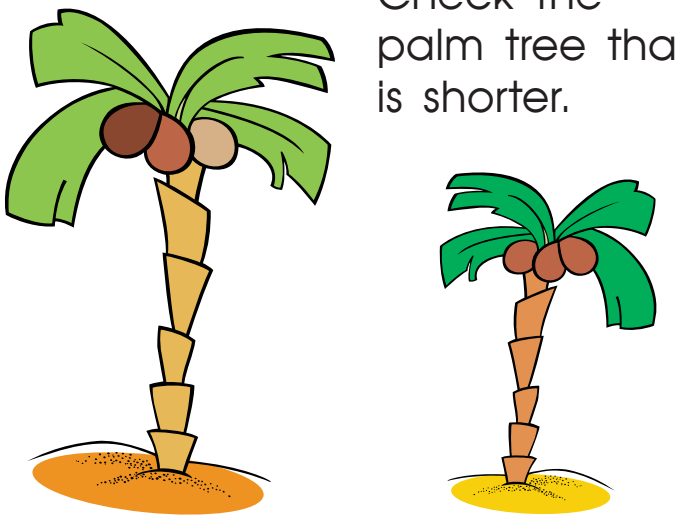

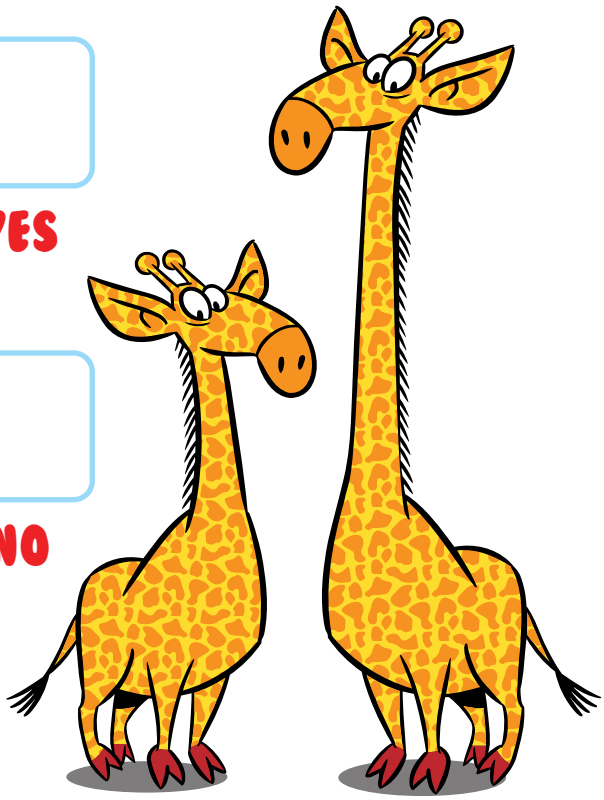

Are these giraffes equally tall?

YES

NO

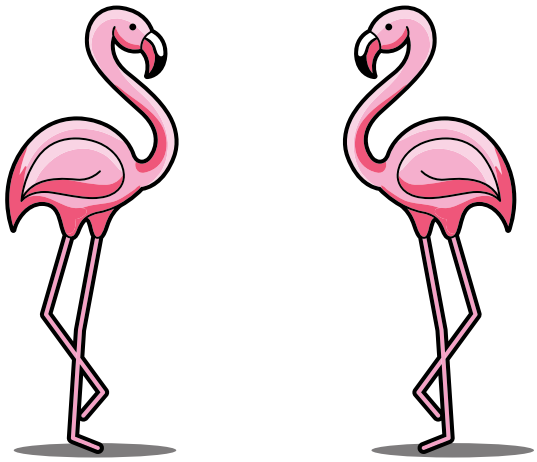

Are these flamingoes equally tall?

YES

NO

Copyright © 2017 Kids Academy Company. All rights reserved

Get more worksheets at www.kidsacademy.mobi