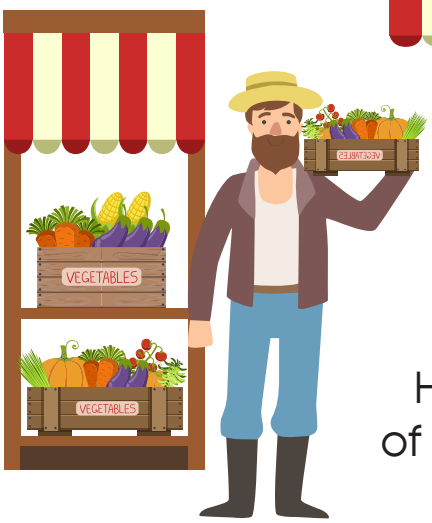


# Matching Numbers to Amounts

Help Farmer Phil count each type of food. Look at each number. Draw a line to the correct amount.

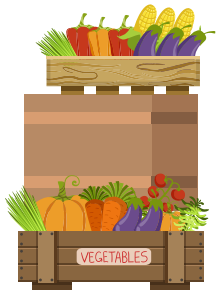


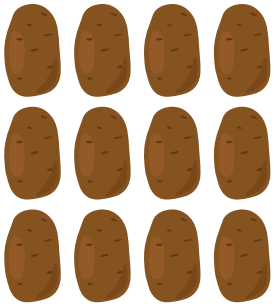

15

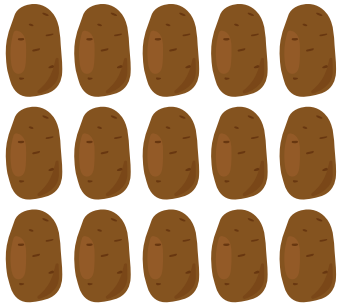

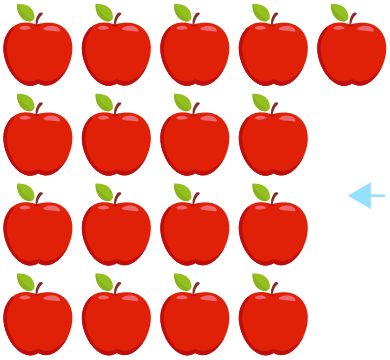

18

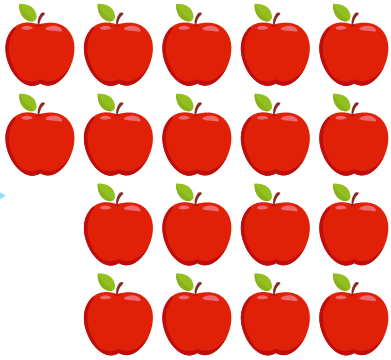

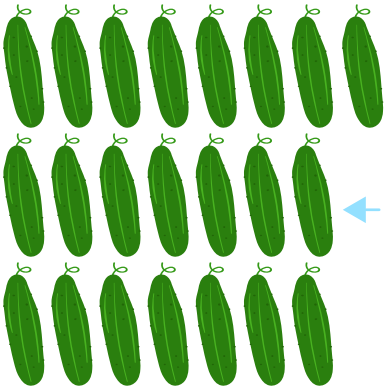

22

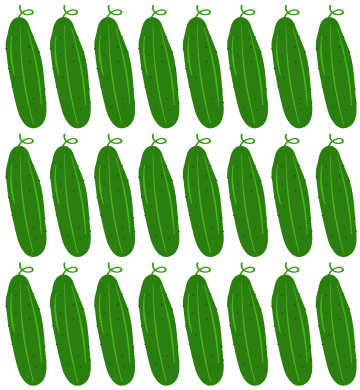

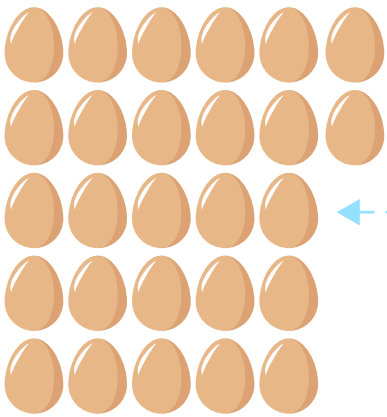

27

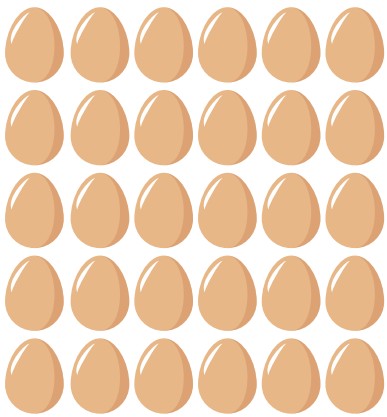

Copyright © 2019 Kids Academy Company. All rights reserved

Get more worksheets at www.kidsacademy.mobi