Rainforest Math

Count the number of animals in each group and check the correct answer.

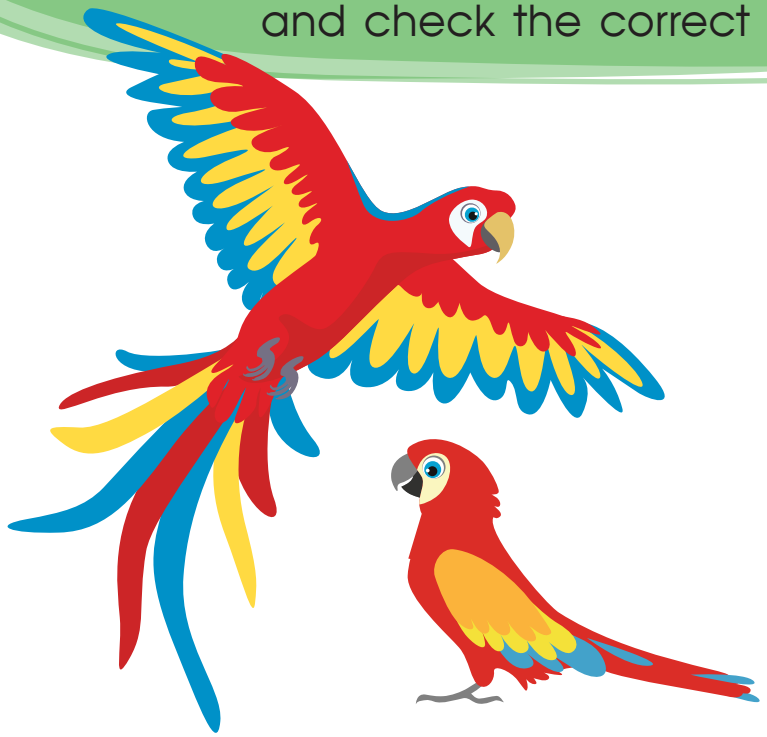

1 2 3

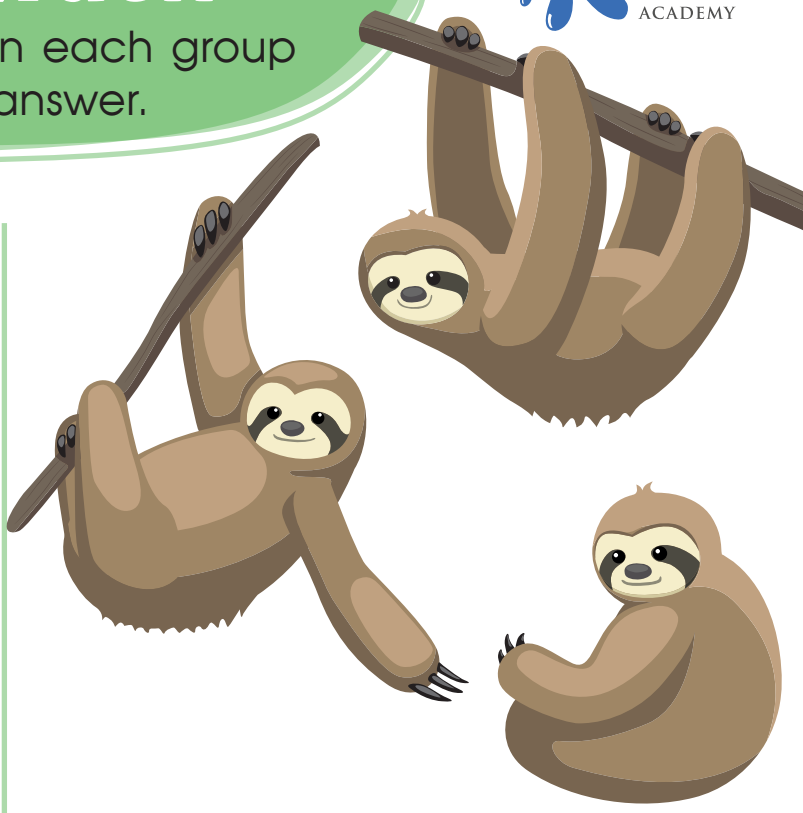

1 2 3

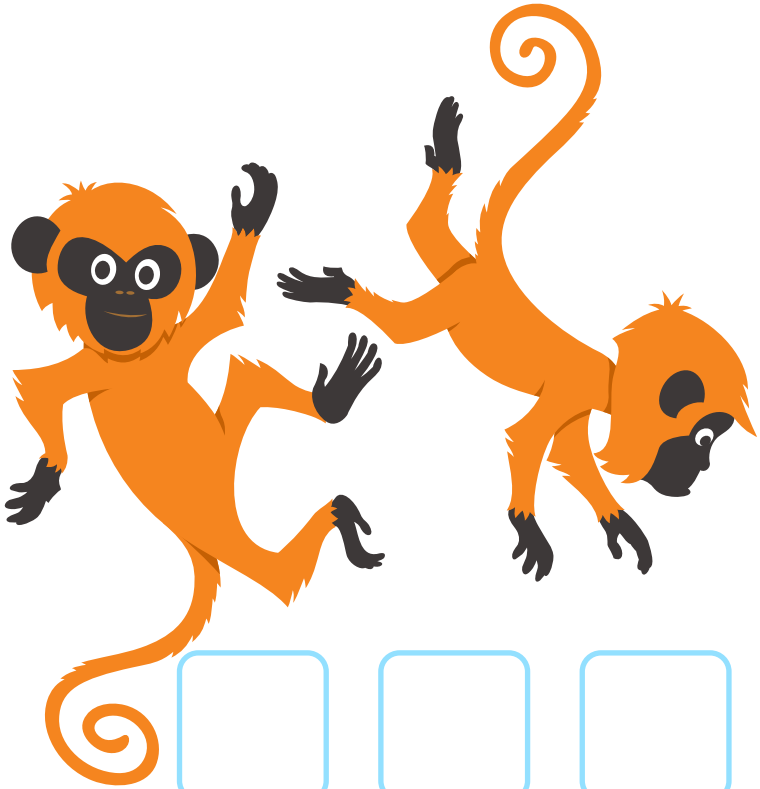

1 2 3

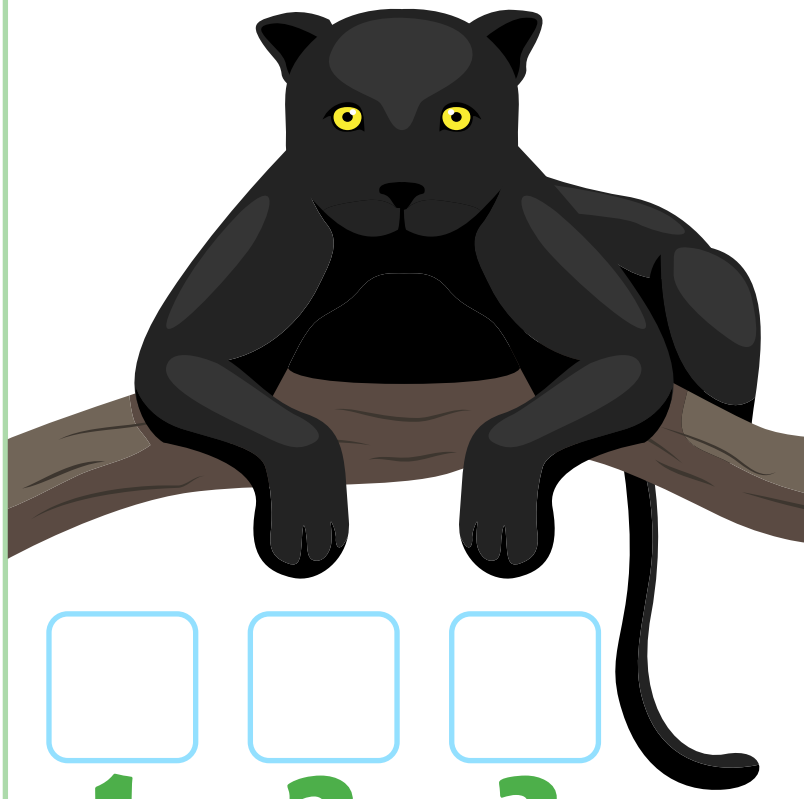

1 2 3

Copyright © 2019 Kids Academy Company. All rights reserved

Get more worksheets at www.kidsacademy.mobi